Learning Resources®
Building Someone Amazing™

Number Blocks

Number Magic

Worksheet 1 b

2 + ☐ = 3

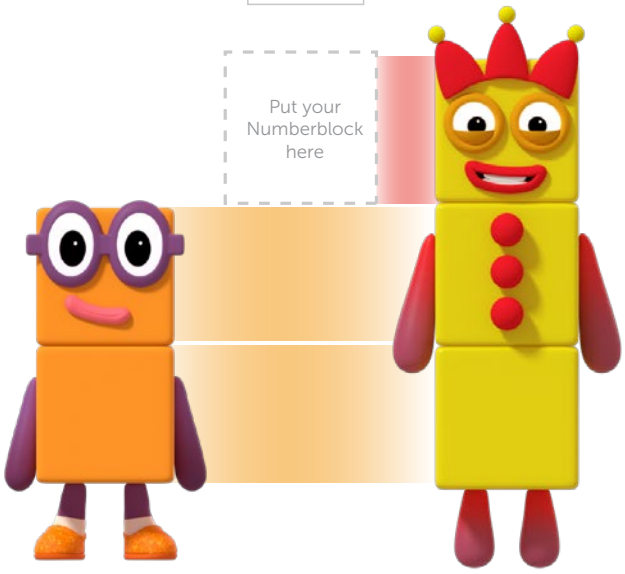

2 + ☐ = 4

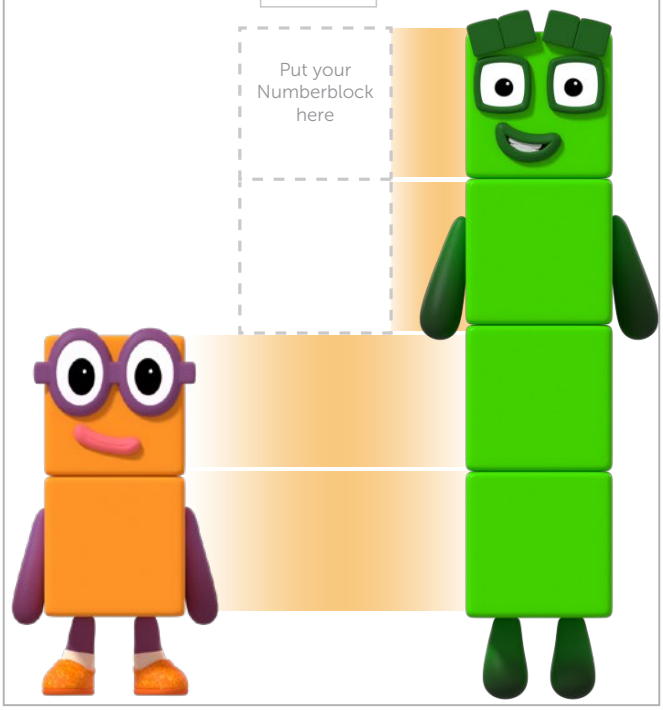

☐ + 1 = 4

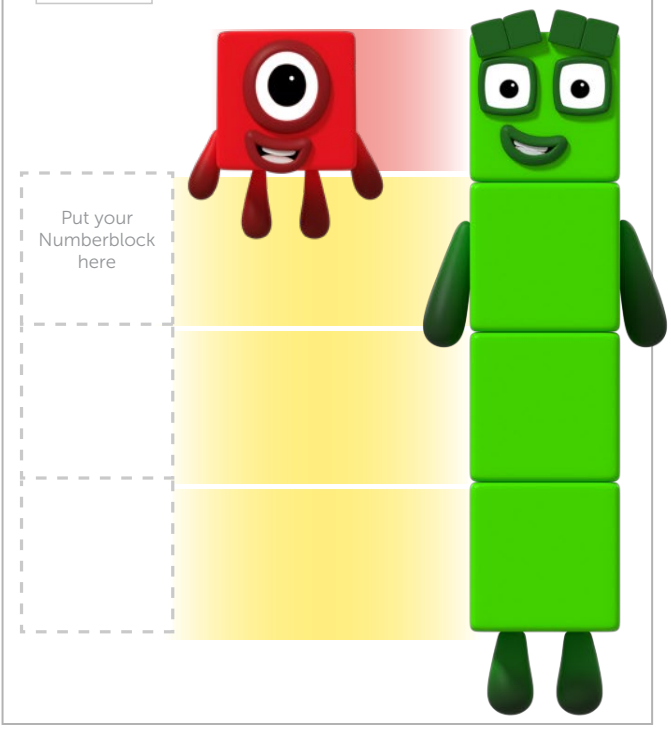

☐ + 1 = 5

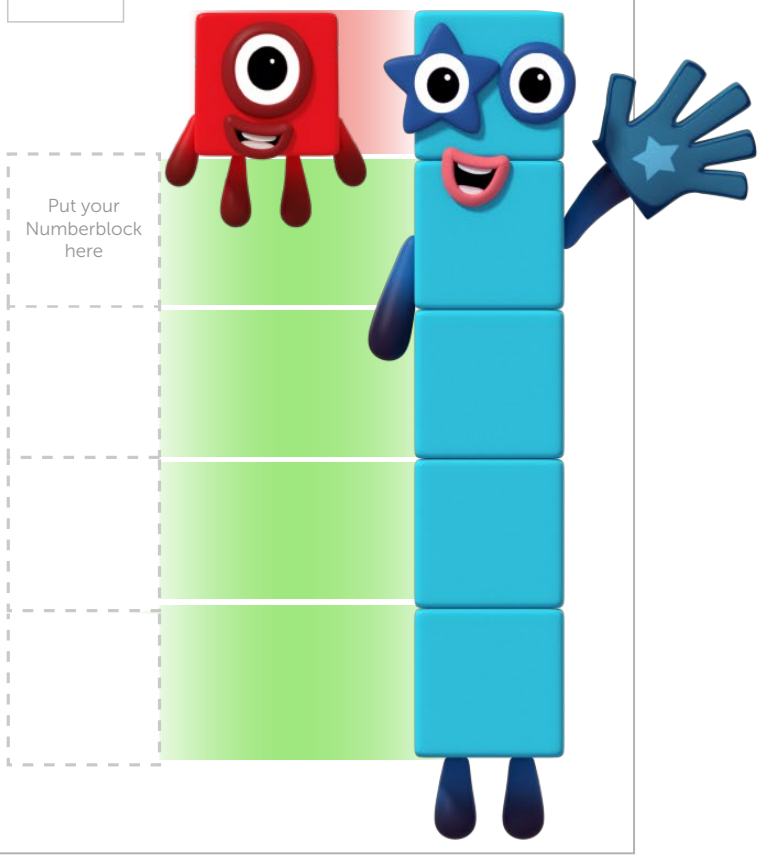

For more Numberblocks fun head over to www.learningblocks.tv or search 'Numberblocks' on YouTube

©2021 Learning Resources Ltd ©2021 Alphablocks Ltd. All rights reserved